# WARM UP

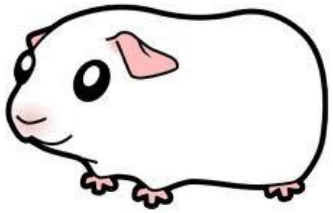

x

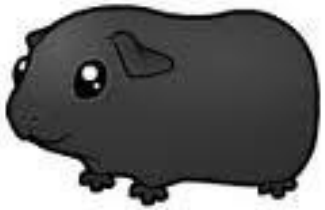

Black

Two guinea pigs, a white male and a black female, are to be bred. White is a recessive gene.

The female could be homozygous dominant or heterozygous.

Use the Punnett Squares to make two predictions about the offspring.

Possible Genotypes:
Possible Phenotypes:

Possible Genotypes:
Possible Phenotypes: